Lancashire Curriculum Tests

Year 1 – End of Spring Term

(On track to meet end of year expectations)

Mathematics

Paper 2: reasoning

First name	
Middle name	
Last name	

Total marks	

Lancashire County Council

© Lancashire County Council 2017

Practice question

1

1 mark

© Lancashire County Council 2017

2

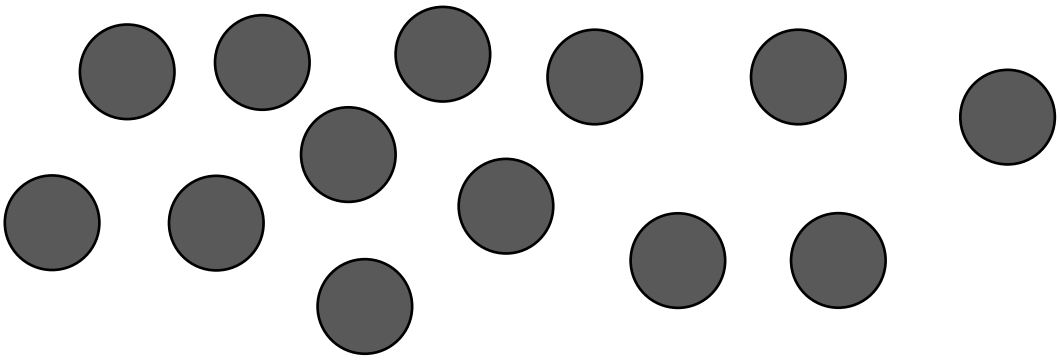

1 mark

3

1 mark

© Lancashire County Council 2017

4

1 mark

5

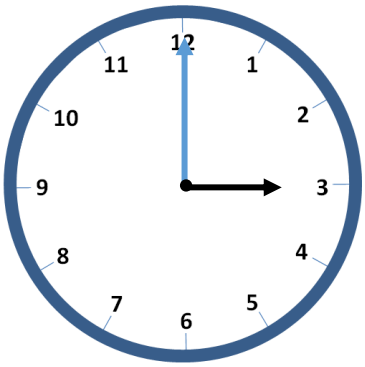

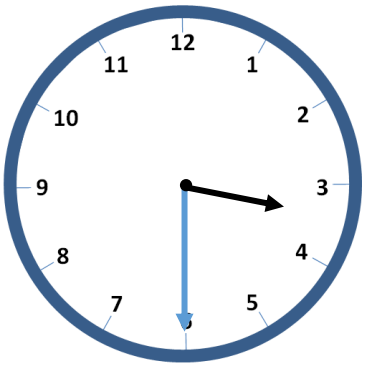

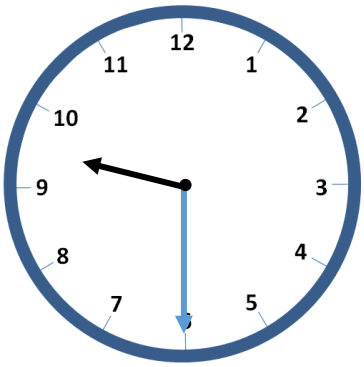

1 mark

© Lancashire County Council 2017

6 Match the word to the number.

eleven	8
eight	18
eighteen	11

1 mark

7 Fill in the missing numbers in the empty circles.

78 77 76 ◯ 74 73 ◯ 71 70 ◯ 68

2 marks

© Lancashire County Council 2017

8

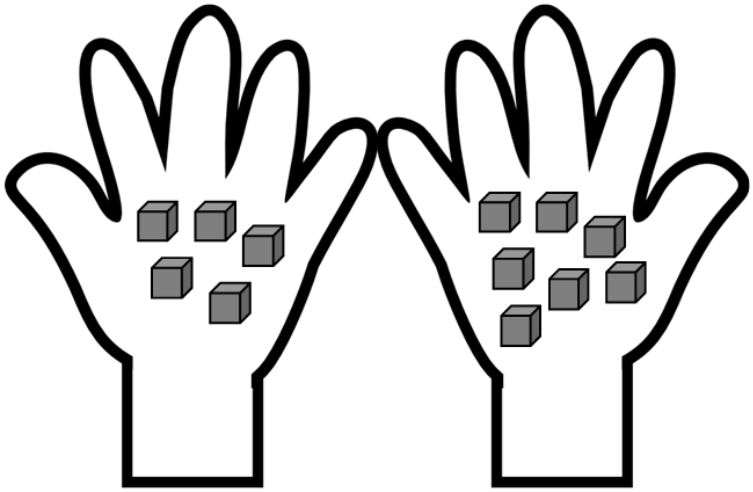

Lin has 5 bricks in one hand and 7 bricks in the other hand.

She makes a tower with all of the bricks.

How many bricks are in Lin's tower?

bricks

1 mark

9 Circle the number that is **10 more** than 20.

10 30 21

1 mark

© Lancashire County Council 2017

10 Lin, Ben and Sara weighed their dogs.

Lin's dog	14kg
Ben's dog	9kg
Sara's dog	12kg

Who has the **lightest** dog?

_____

1 mark

How much **heavier** is Lin's dog than Sara's dog?

kg

1 mark

© Lancashire County Council 2017

11 Circle the coin in the **wrong** place.

less than 10p	more than 10p
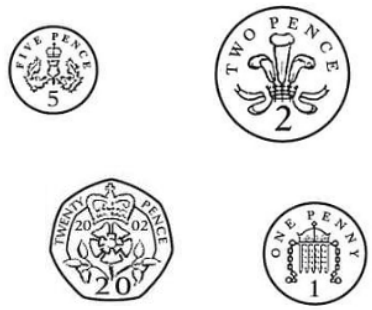	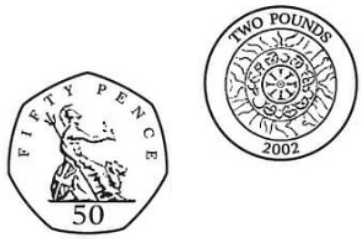

1 mark

12 Write these numbers in order starting with the **smallest**.

One has been done for you.

26 ~~3~~ 18 16 13

3 _____

1 mark

© Lancashire County Council 2017

13

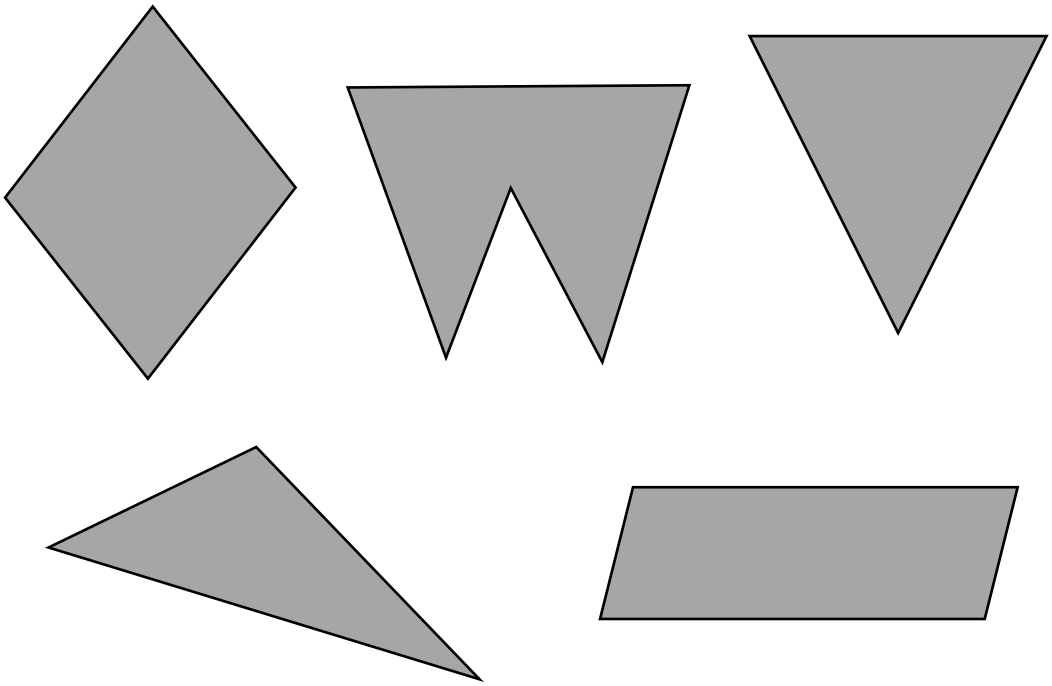

Tick **all** the triangles.

1 mark

14

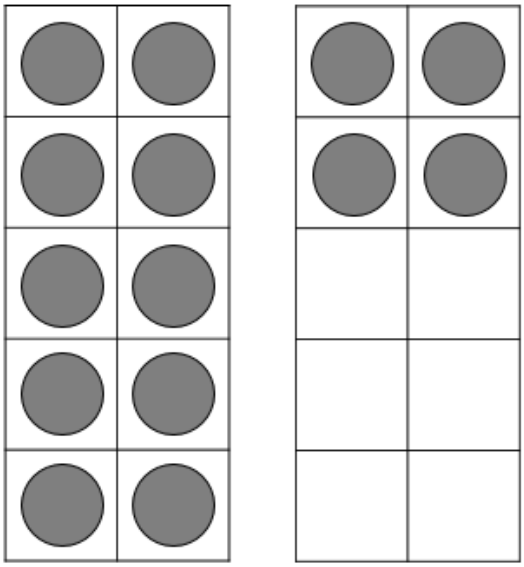

How many **more** counters are needed to make 20?

1 mark

© Lancashire County Council 2017

15 Tick the balance that shows that the car is **heavier** than the ball.

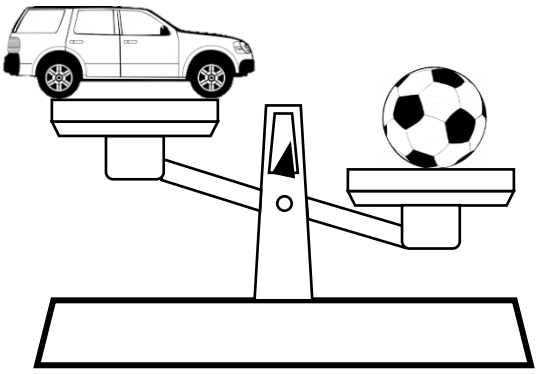

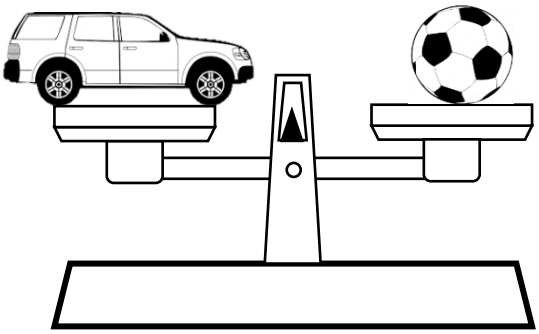

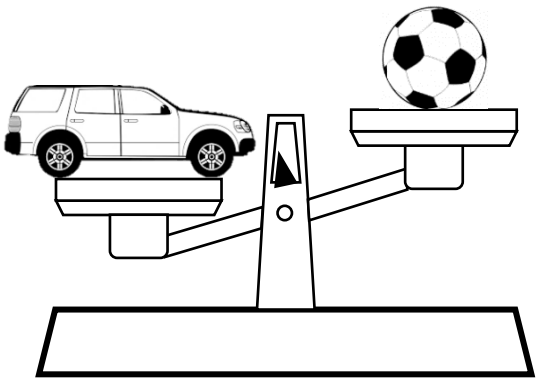

☐

1 mark

© Lancashire County Council 2017

16

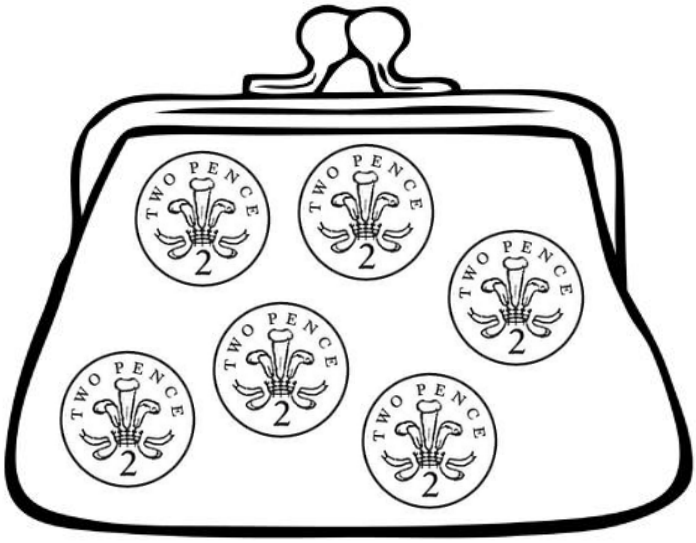

How much money does Lin have in her purse?

p

1 mark

17

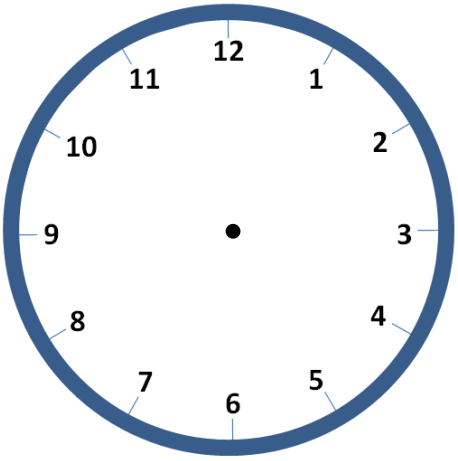

Draw the hands on the clock to show **8 o'clock**.

1 mark

© Lancashire County Council 2017

18

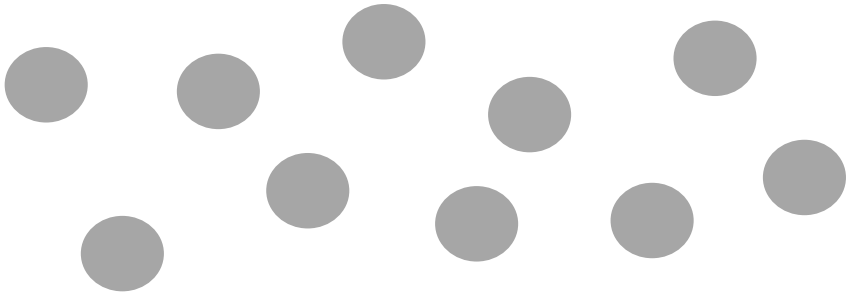

Find **half** of 10.

1 mark

19 The table shows how long it took each child to walk to school.

Lin	12 minutes
Ben	15 minutes
Sara	9 minutes

Whose journey took the **longest** time?

1 mark

© Lancashire County Council 2017

20 Tick **all** the cuboids.

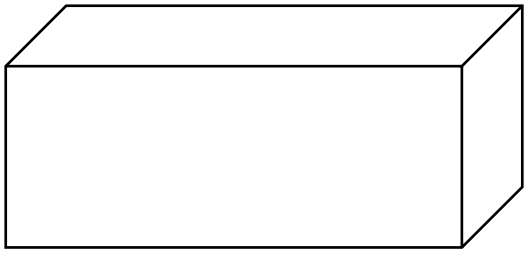

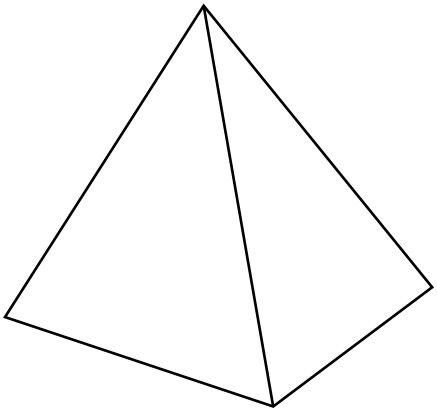

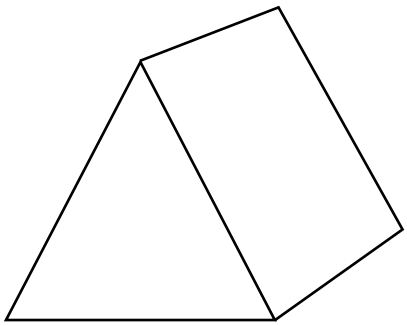

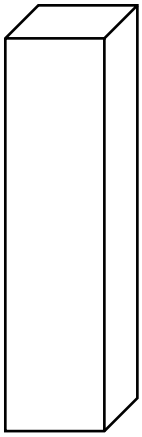

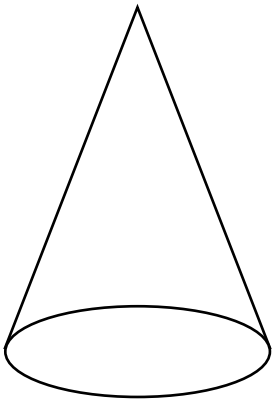

☐

1 mark

© Lancashire County Council 2017

21

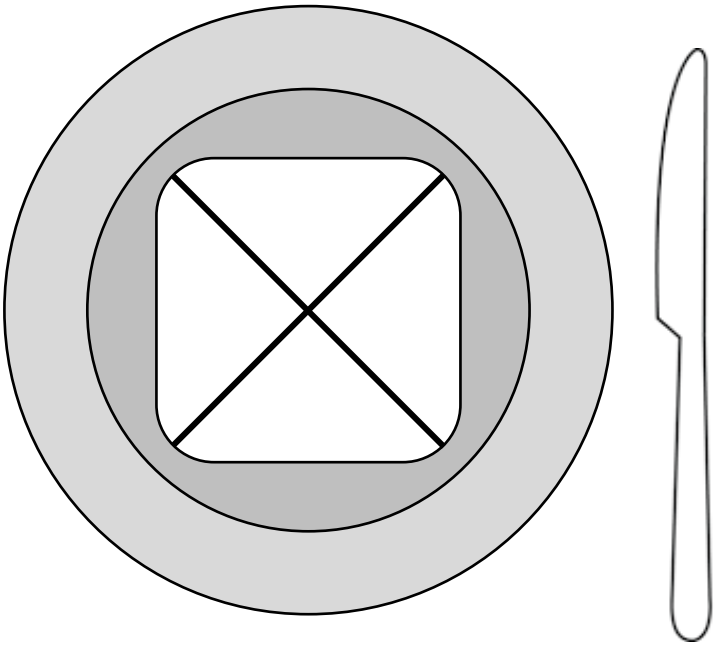

This sandwich has been cut into **four** equal sized pieces.

Ben takes **one** piece of the sandwich from the plate.

What **fraction** of the sandwich has Ben taken?

_____

1 mark

22 Lin had 7 pieces of apple.

She ate 3.

How many does she have **left**?

1 mark

© Lancashire County Council 2017

23

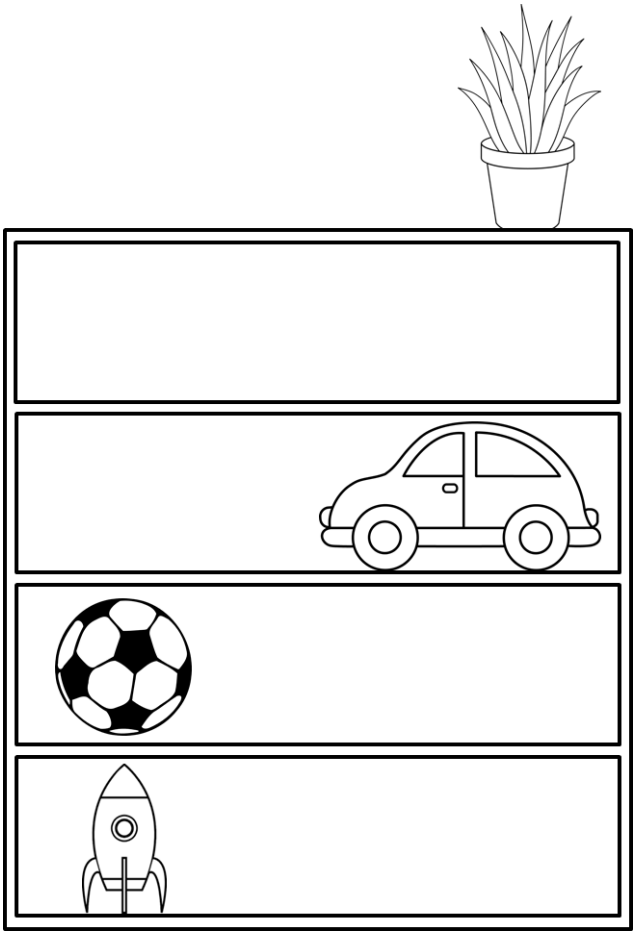

Tick the correct statements.

The rocket is below the ball. ☐

The teddy is between the ball and the rocket. ☐

The plant is on top of the bookcase. ☐

☐

2 marks

© Lancashire County Council 2017

24

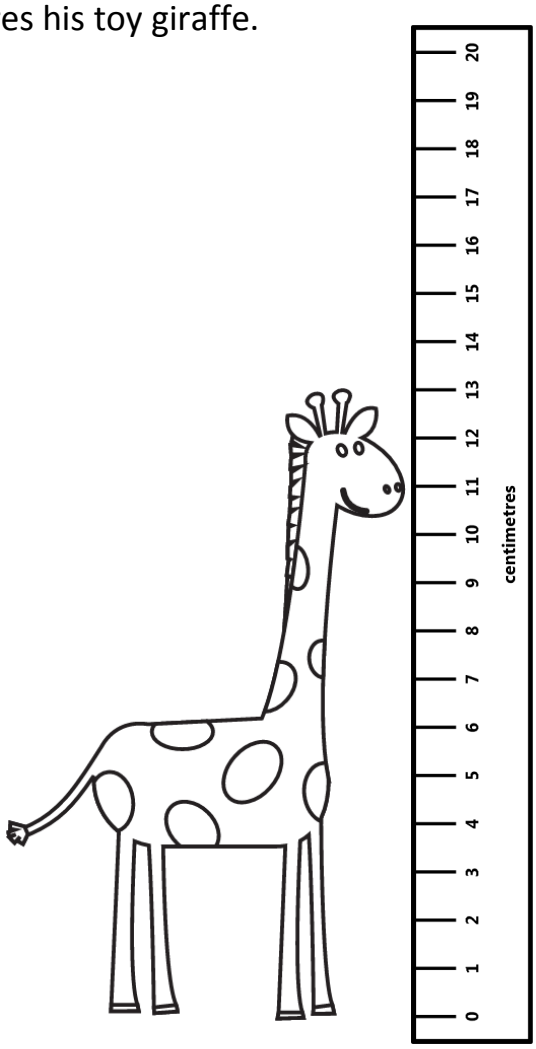

Ben measures his toy giraffe.

How tall is the giraffe?

cm

1 mark

25

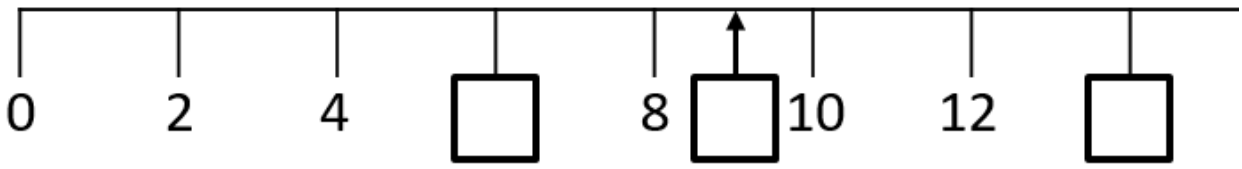

Write the correct numbers in the boxes.

2 marks

© Lancashire County Council 2017

26

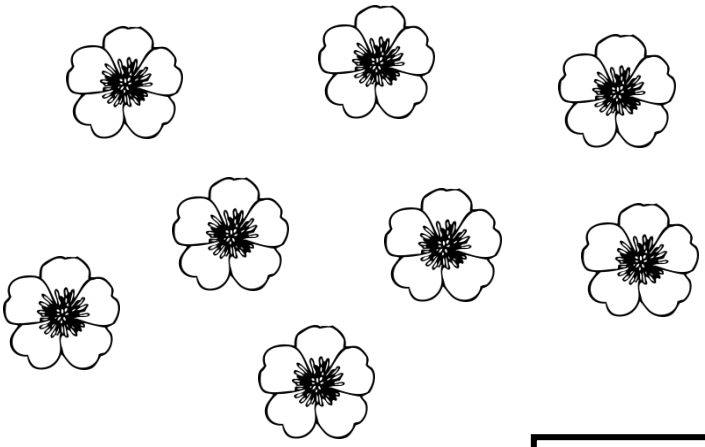

Sara had 8 flowers.

She gave **half** to Lin.

How many flowers did she have **left**?

flowers

1 mark

27

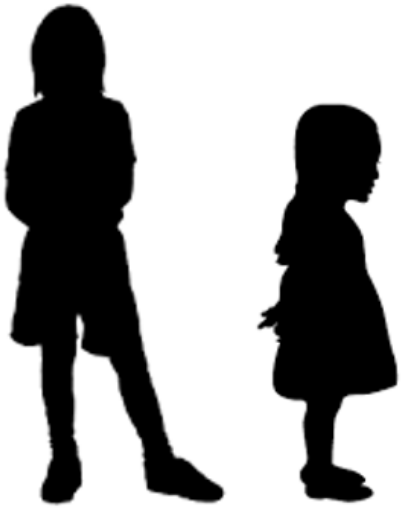

Ben Sara

Who is **taller**?

_____

1 mark

© Lancashire County Council 2017

28 Ben has these number cards.

3	2	5

Use Ben's cards to complete each number sentence correctly.

☐ + ☐ = ☐

☐ = ☐ + ☐

☐ - ☐ = ☐

☐

2 marks

© Lancashire County Council 2017

29

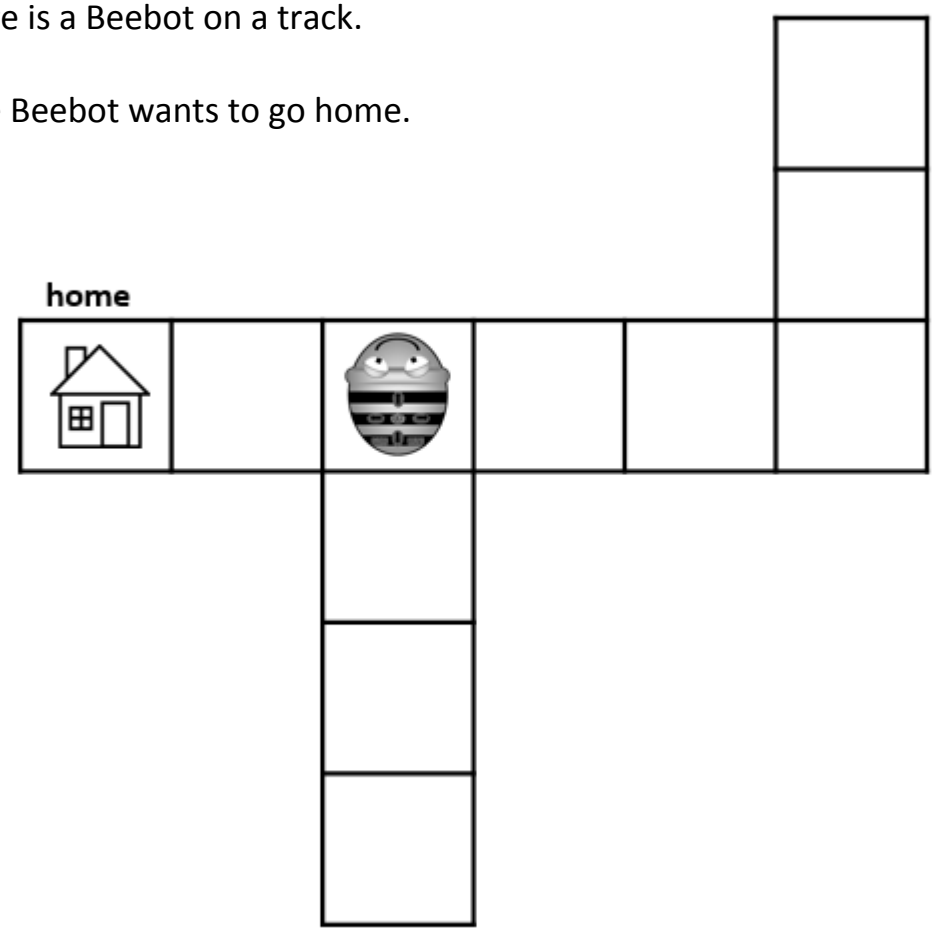

Here is a Beebot on a track.

The Beebot wants to go home.

Circle what the Beebot needs to do next.

turn right

turn left

go forwards

go backwards

1 mark

© Lancashire County Council 2017

30

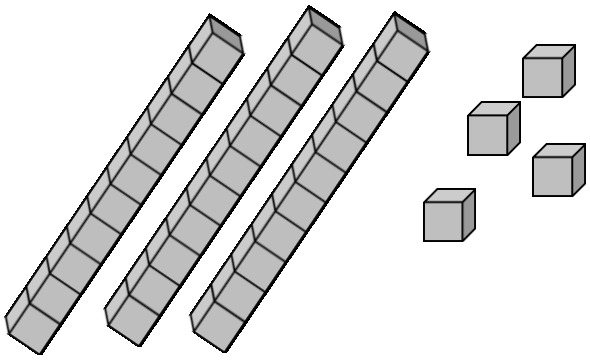

What number is shown by the base 10 equipment?

1 mark

END OF TEST

© Lancashire County Council 2017